Q1.

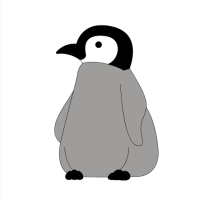

What would be the water image of the given figure?

A. 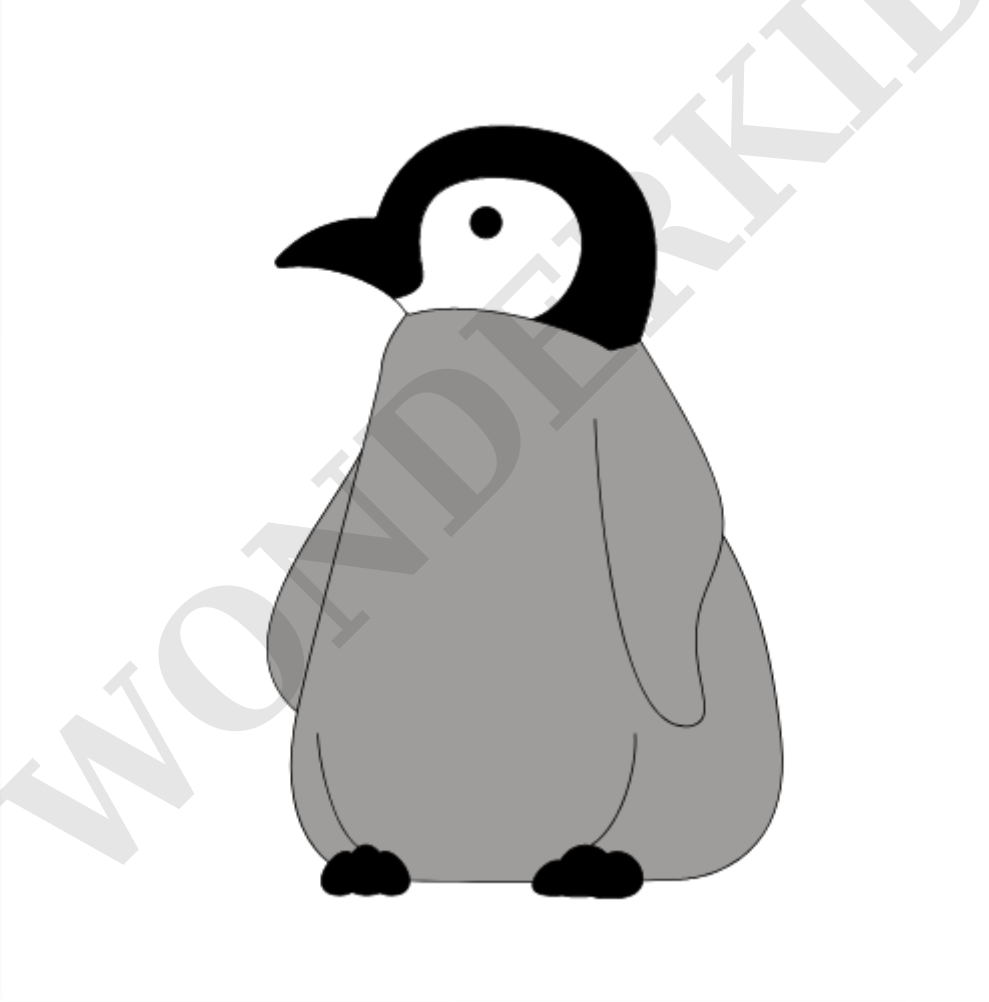

WONDERKIDS

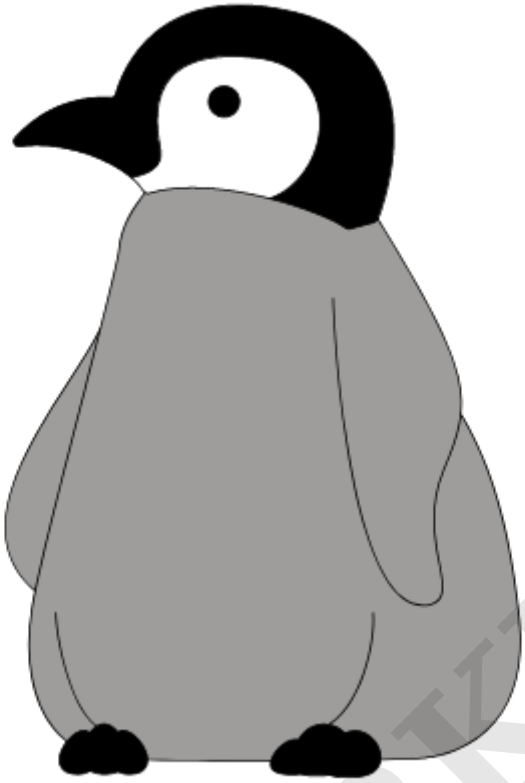

B.

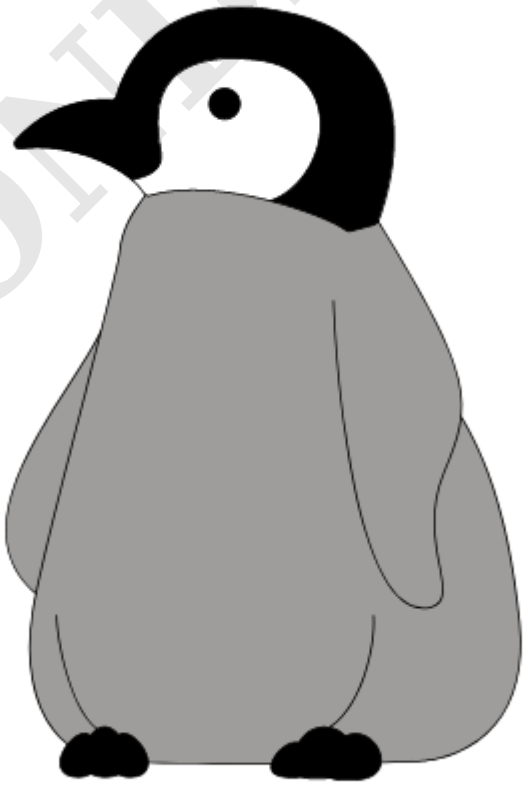

C.

WONDERKIDS

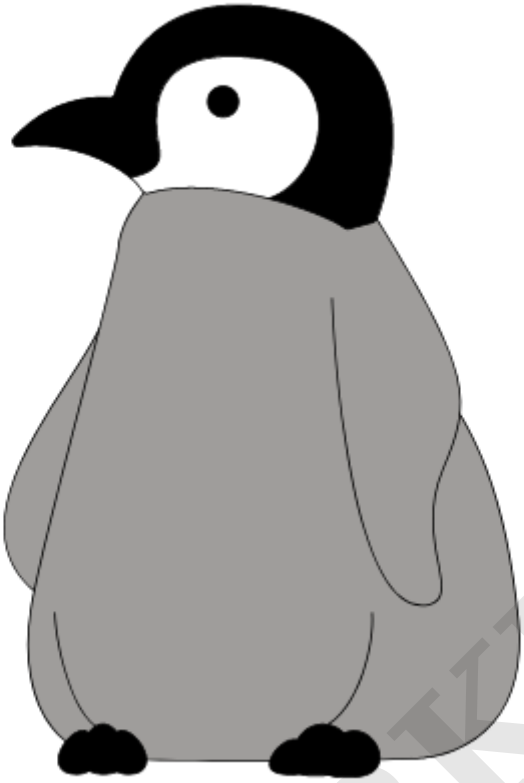

D.

Q2. What would be the water image of the given figure?

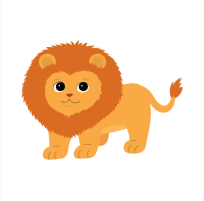

WONDERKIDS

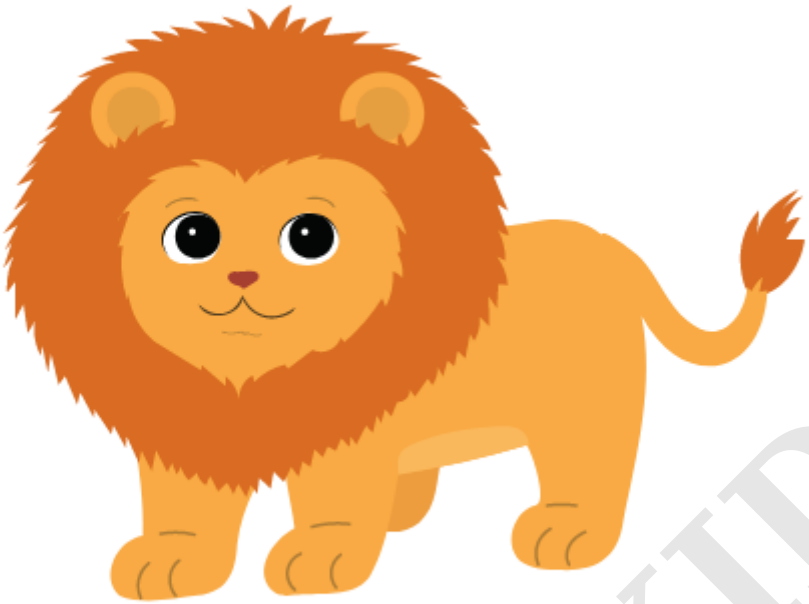

A.

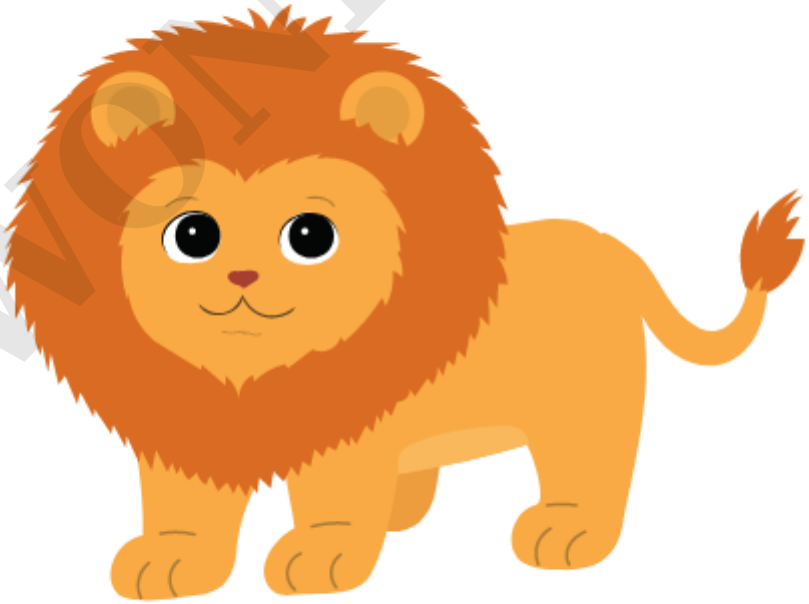

B.

WONDERKIDS

C.

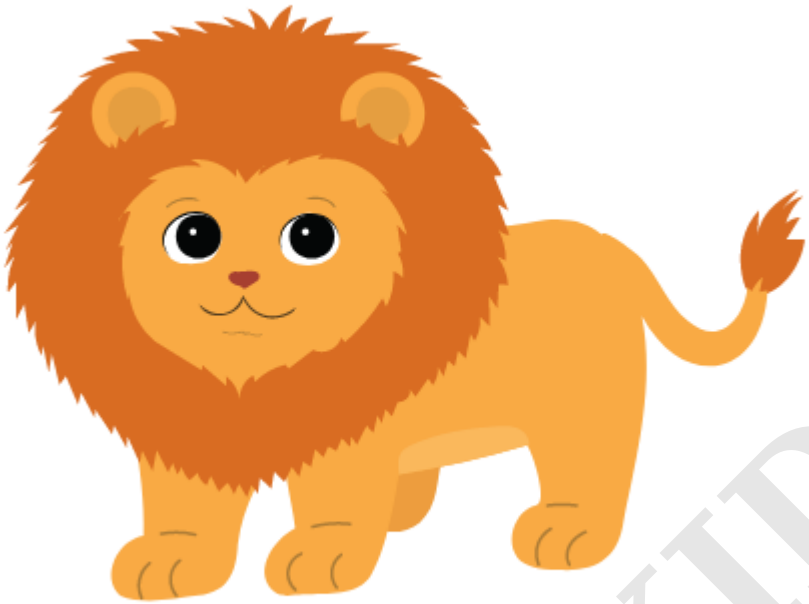

D.

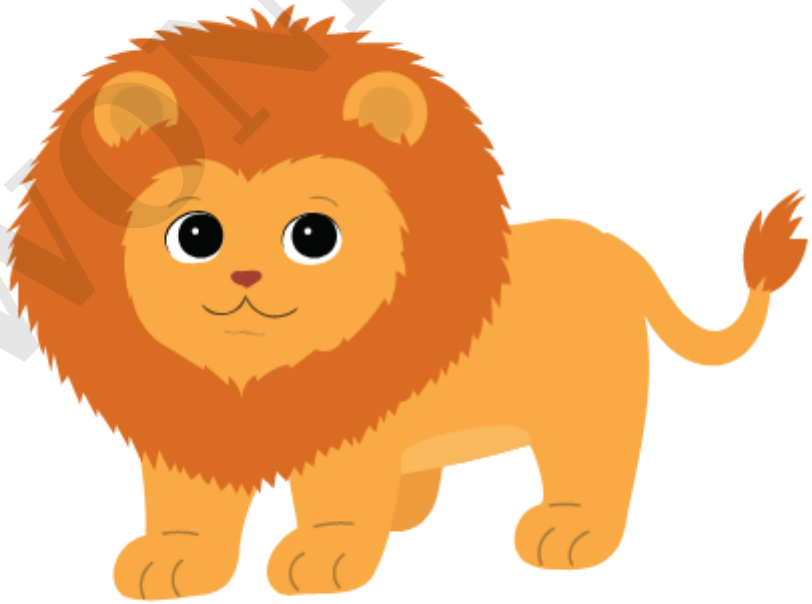

WONDERKIDS

Q3. What would be the mirror image of the given figure?

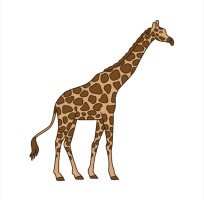

A.

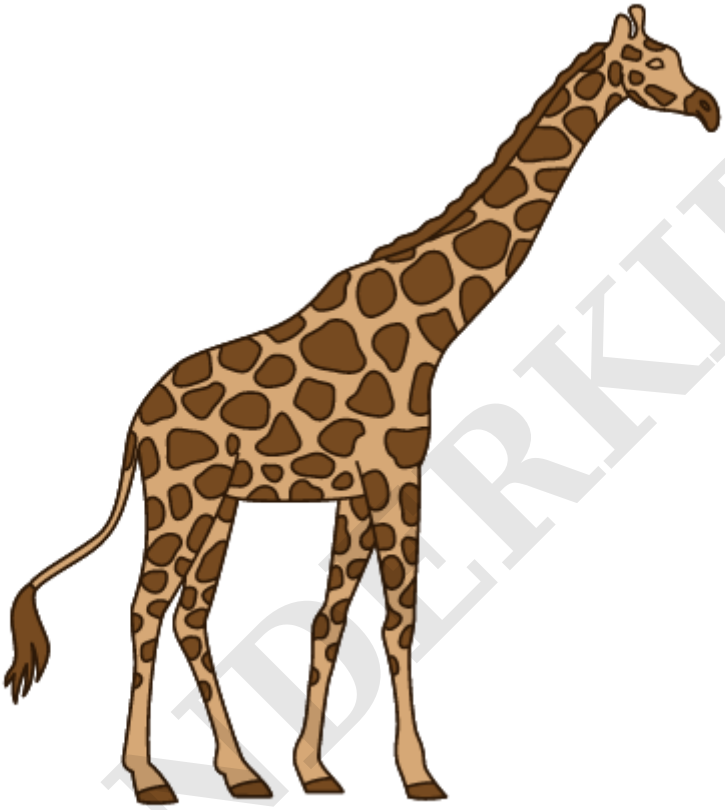

WONDERKIDS

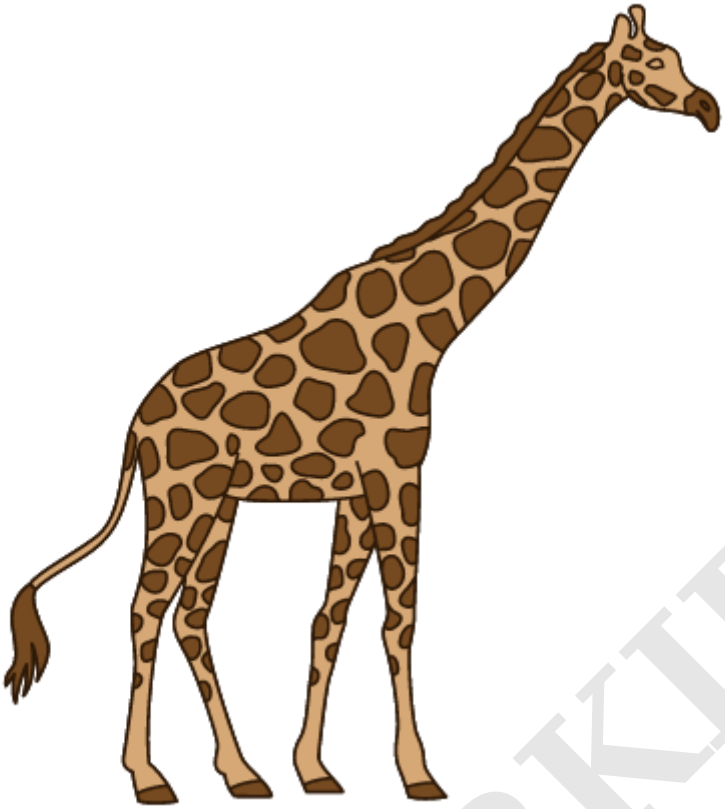

B.

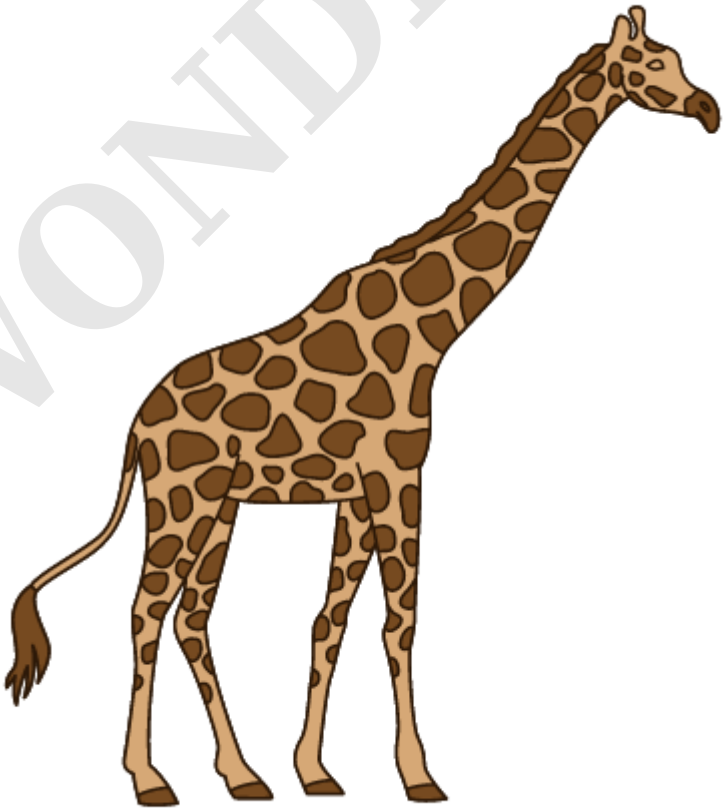

C.

WONDERKIDS

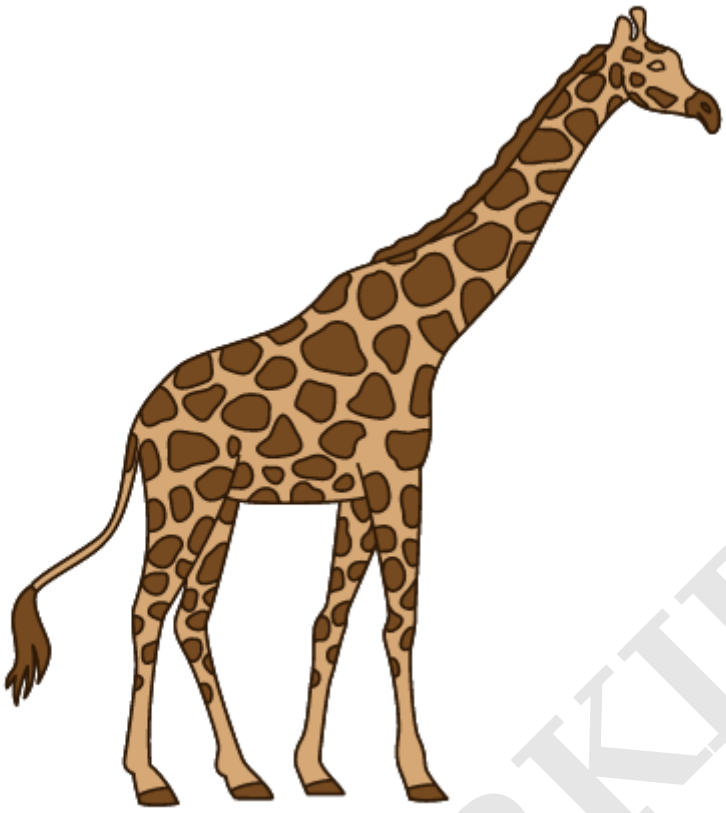

D.

Q4. What would be the water image of the given figure?

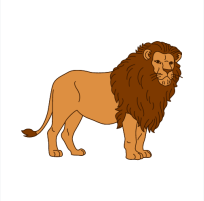

WONDERKIDS

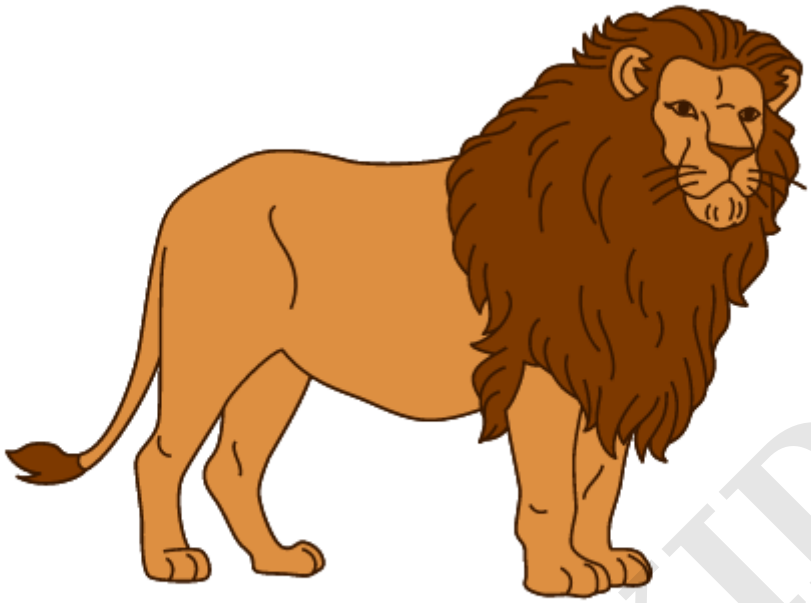

A.

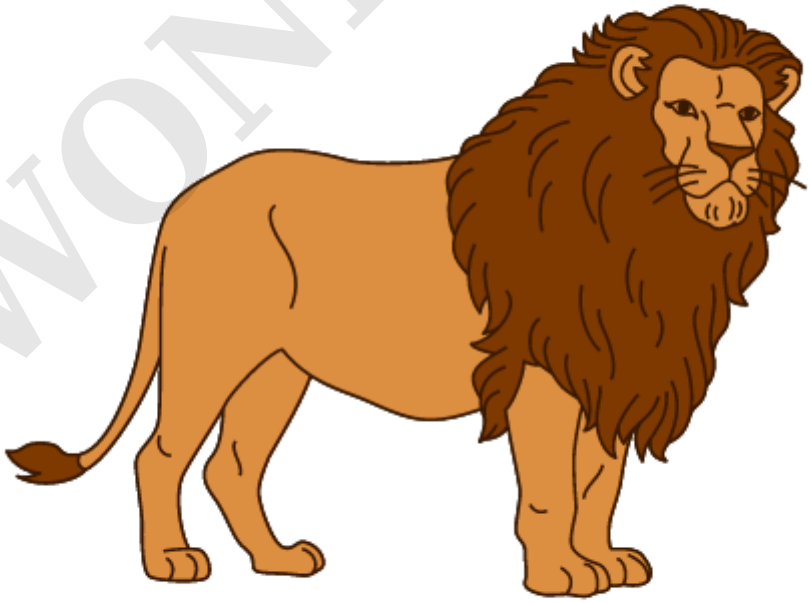

B.

WONDERKIDS

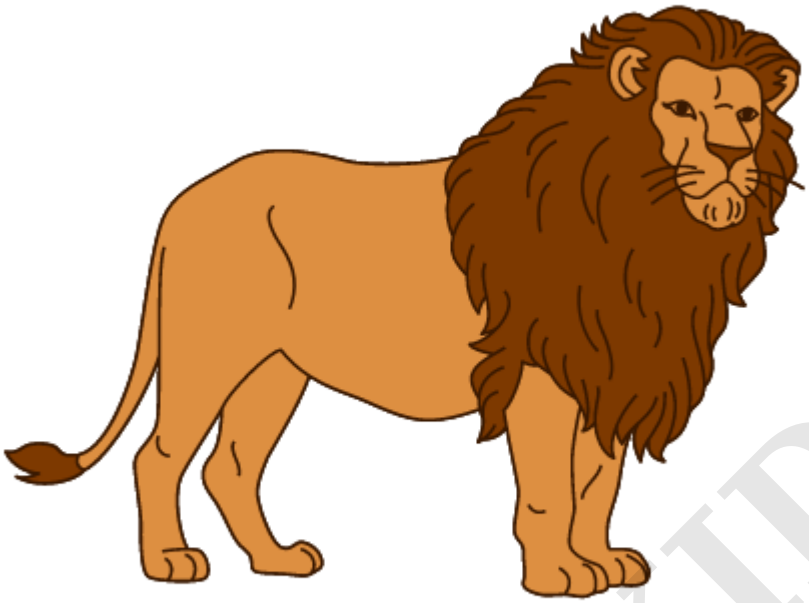

C.

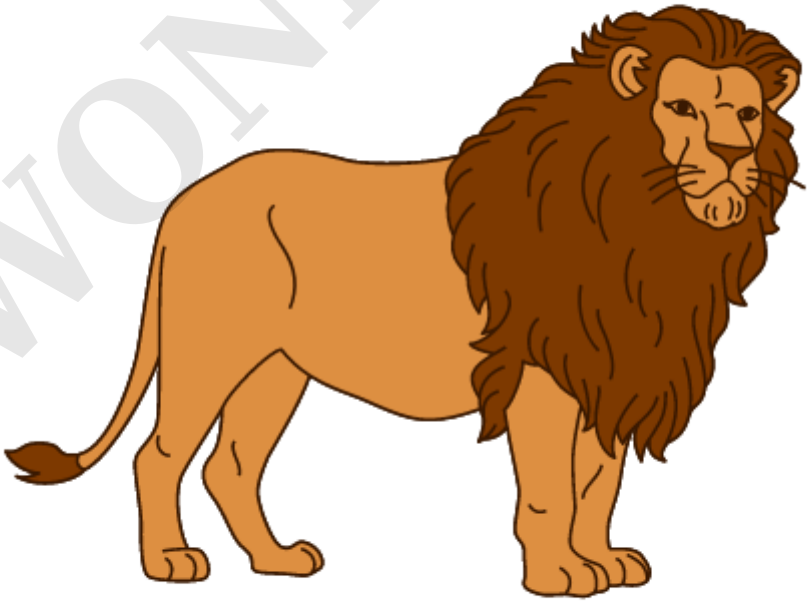

D.

WONDERKIDS

Q5.

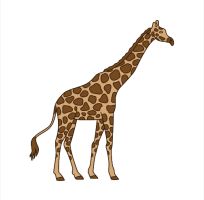

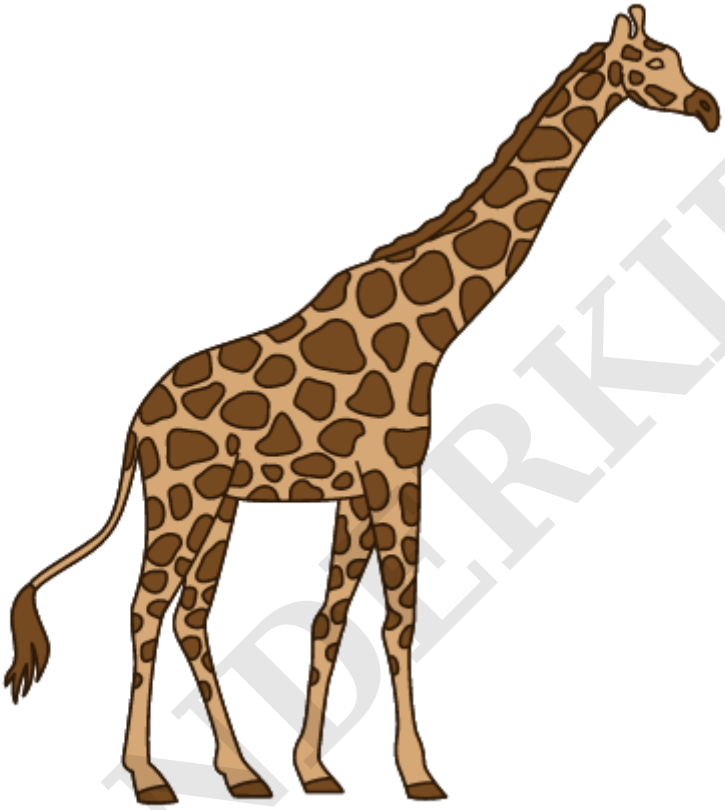

What would be the mirror image of the given figure?

A.

WONDERKIDS

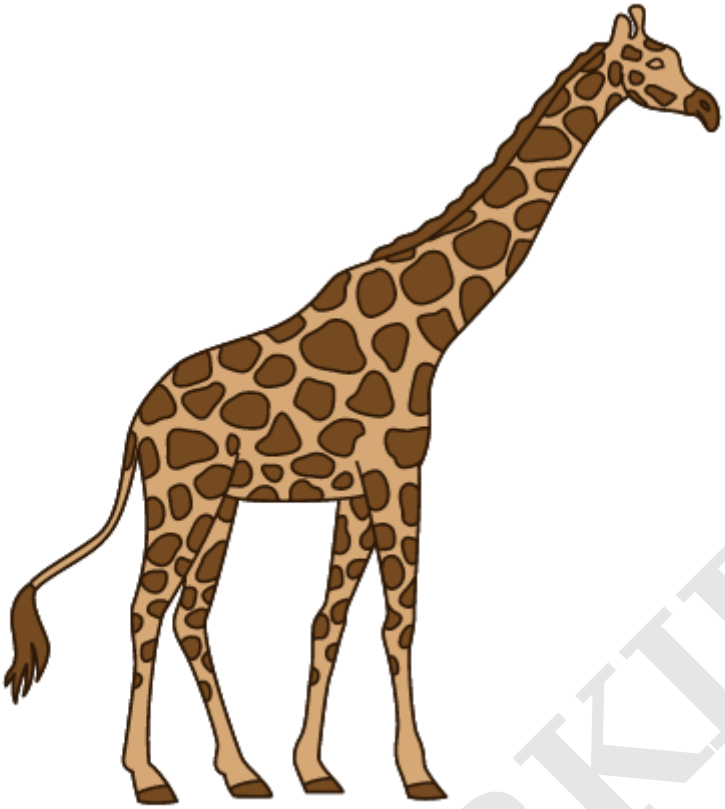

B.

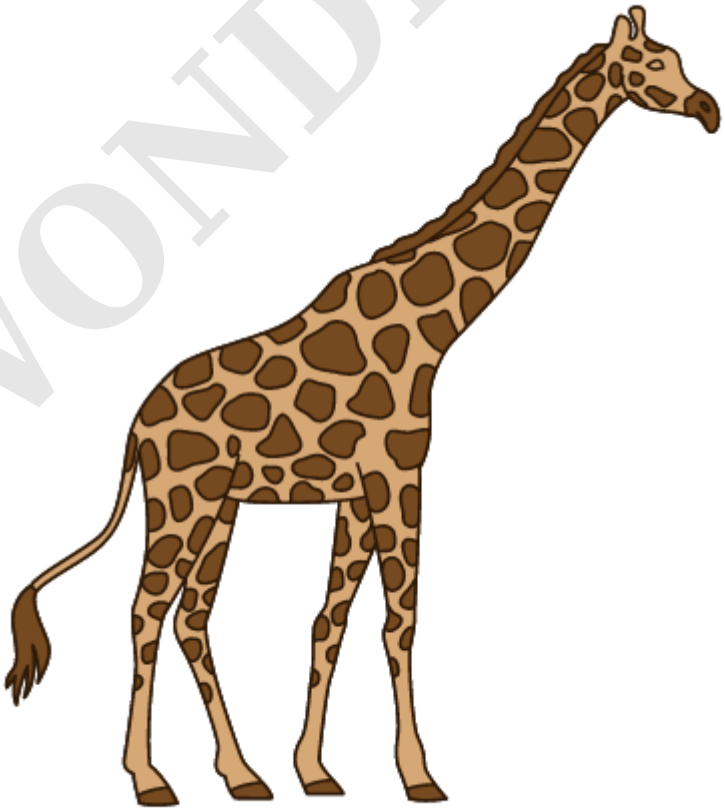

C.

WONDERKIDS

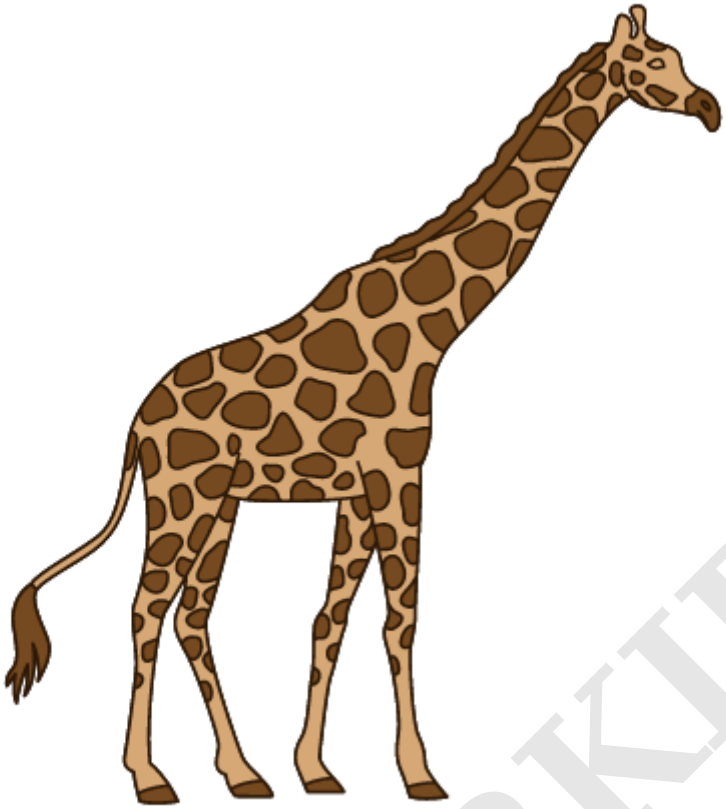

D.

Q6.

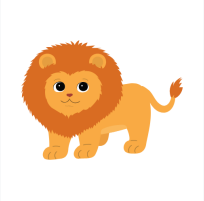

What would be the water image of the given figure?

WONDERKIDS

A.

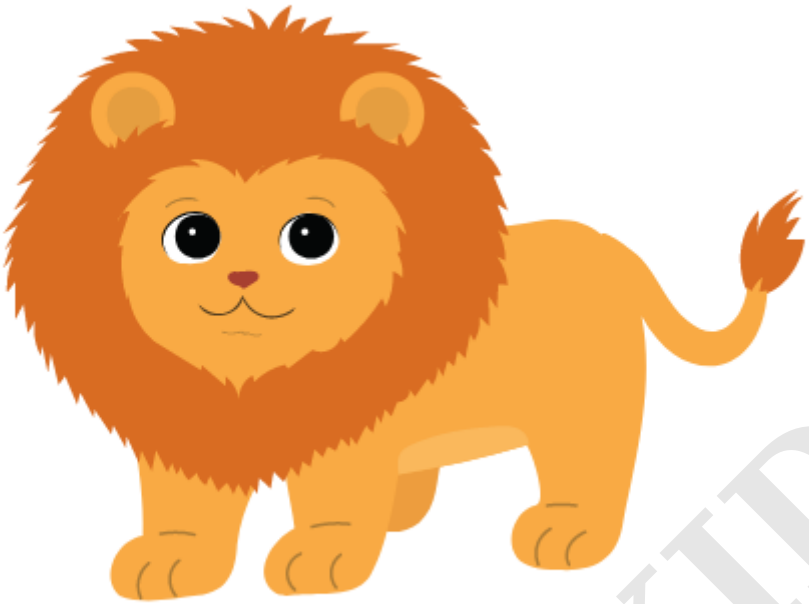

B.

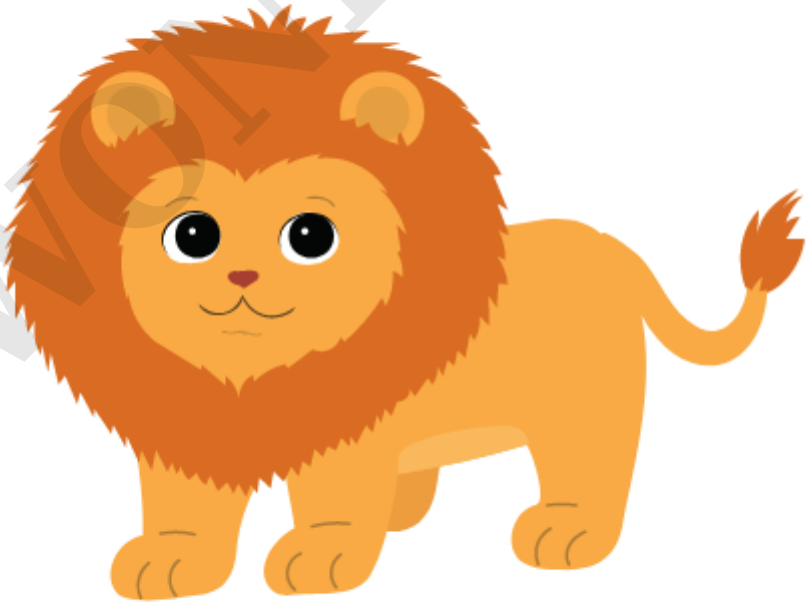

WONDERKIDS

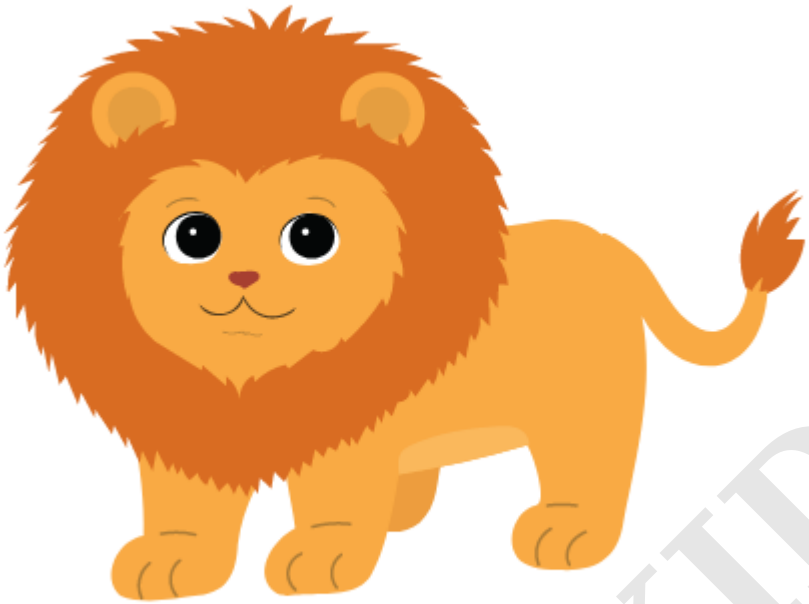

C.

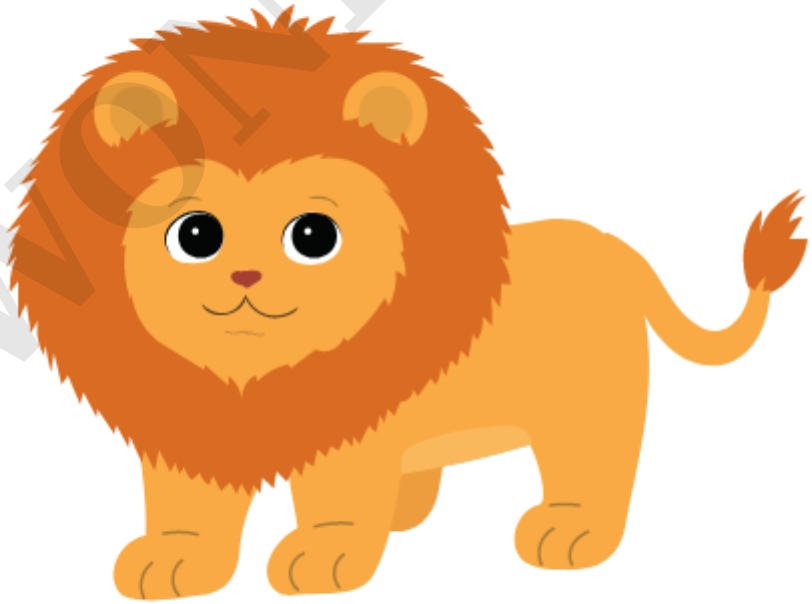

D.

WONDERKIDS

Q7.

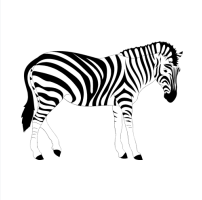

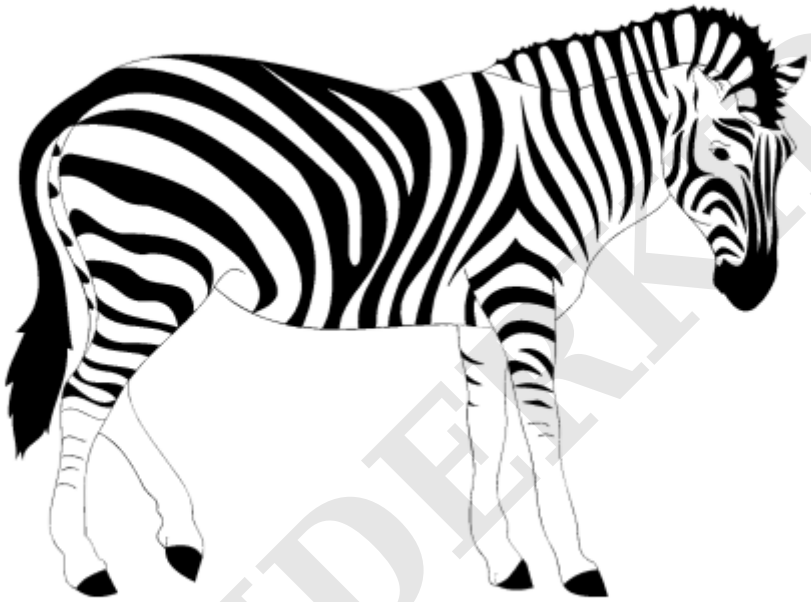

What would be the water image of the given figure?

A.

WONDERKIDS

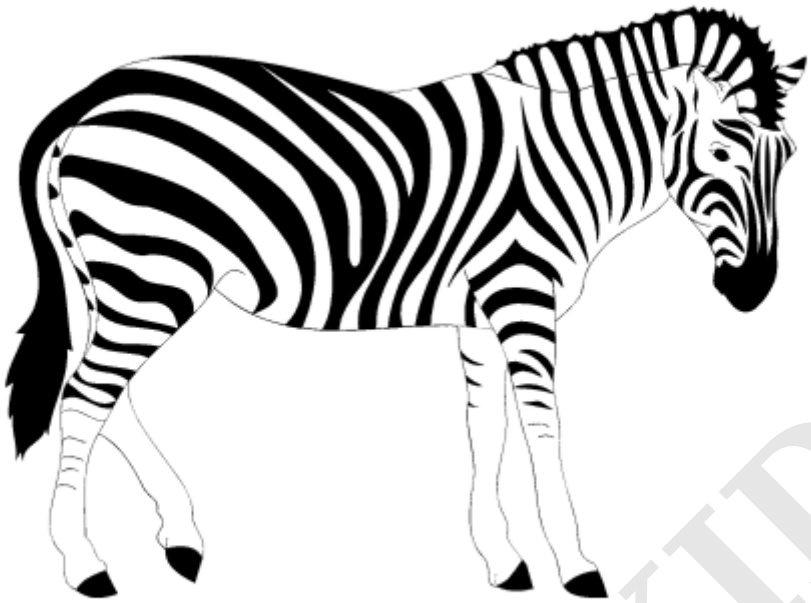

B.

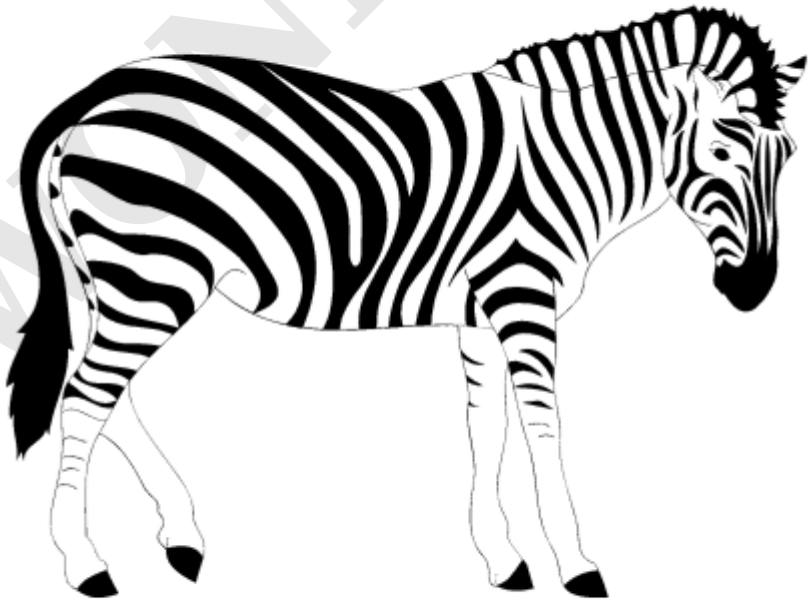

C.

WONDERKIDS

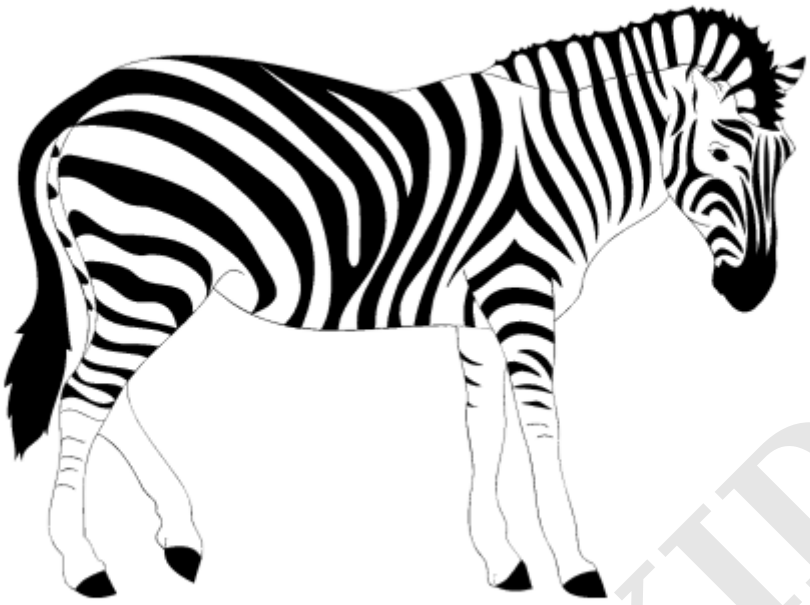

D.

Q8. What would be the water image of the given figure?

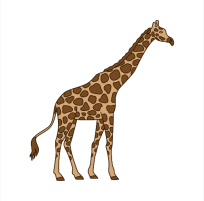

WONDERKIDS

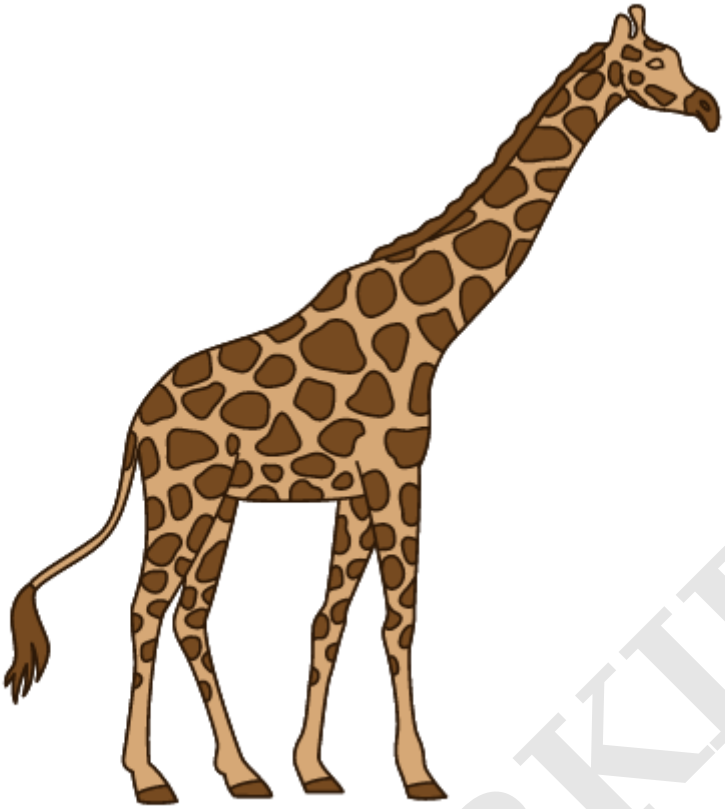

A.

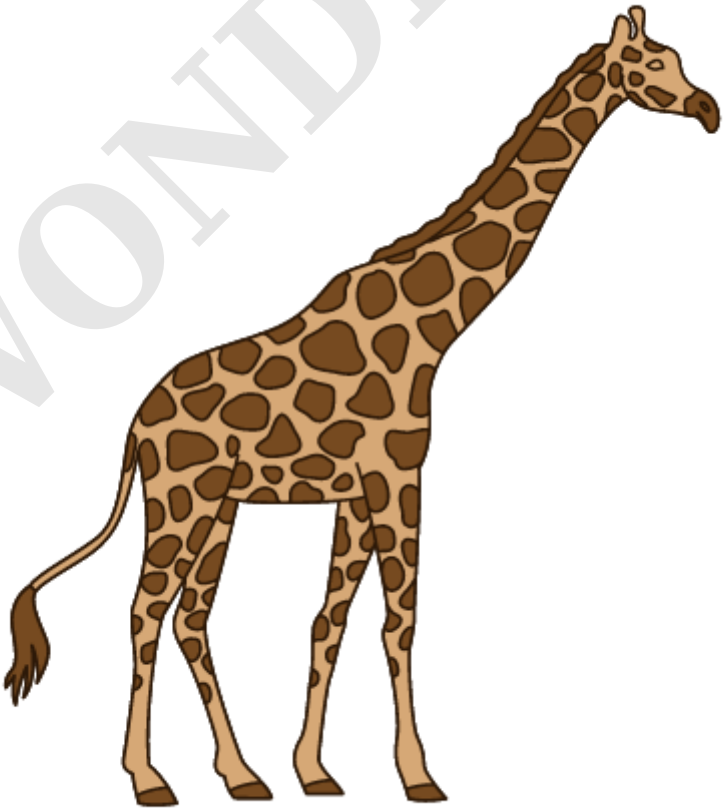

B.

WONDERKIDS

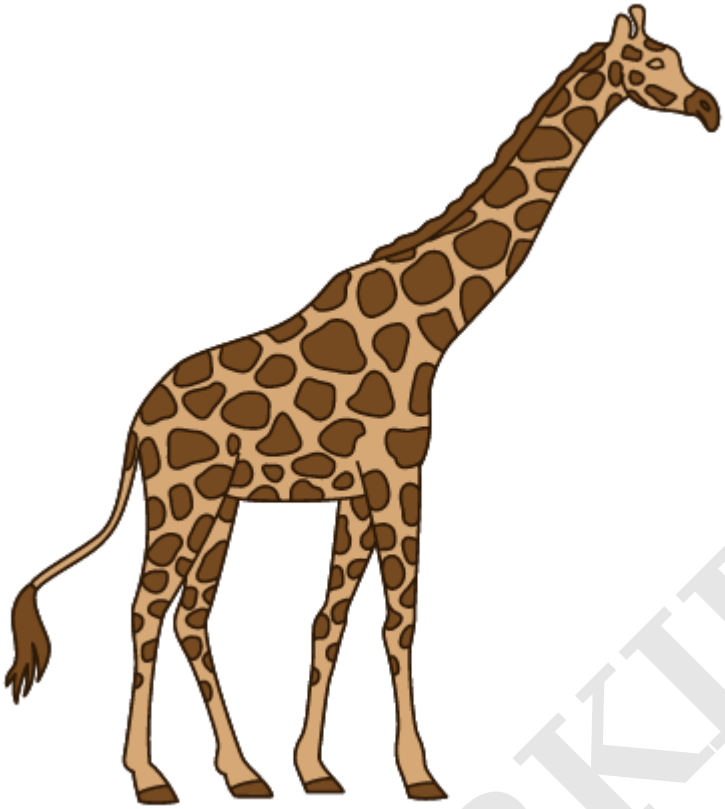

C.

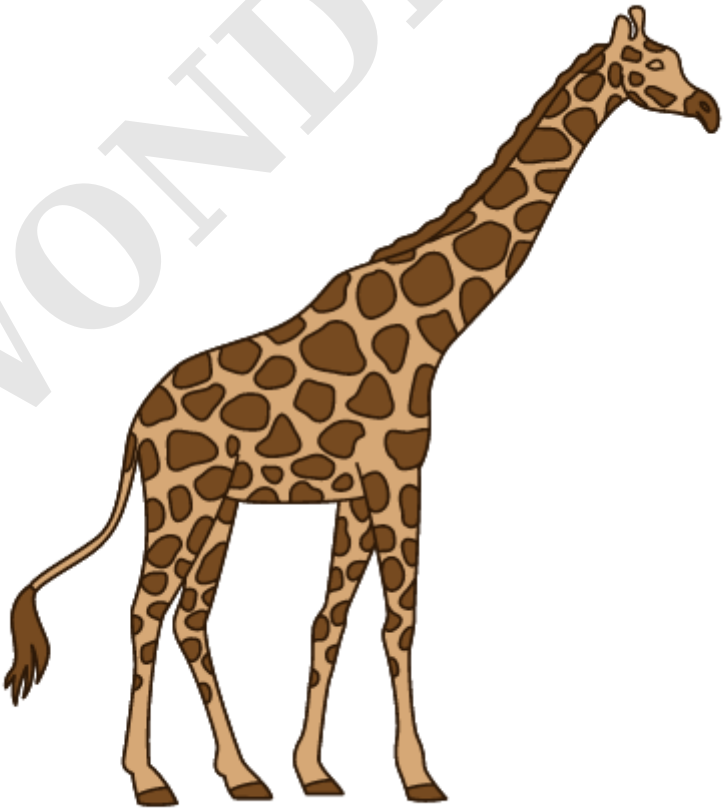

D.

WONDERKIDS

Q9.

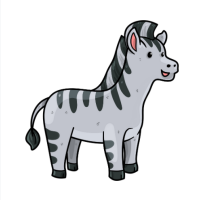

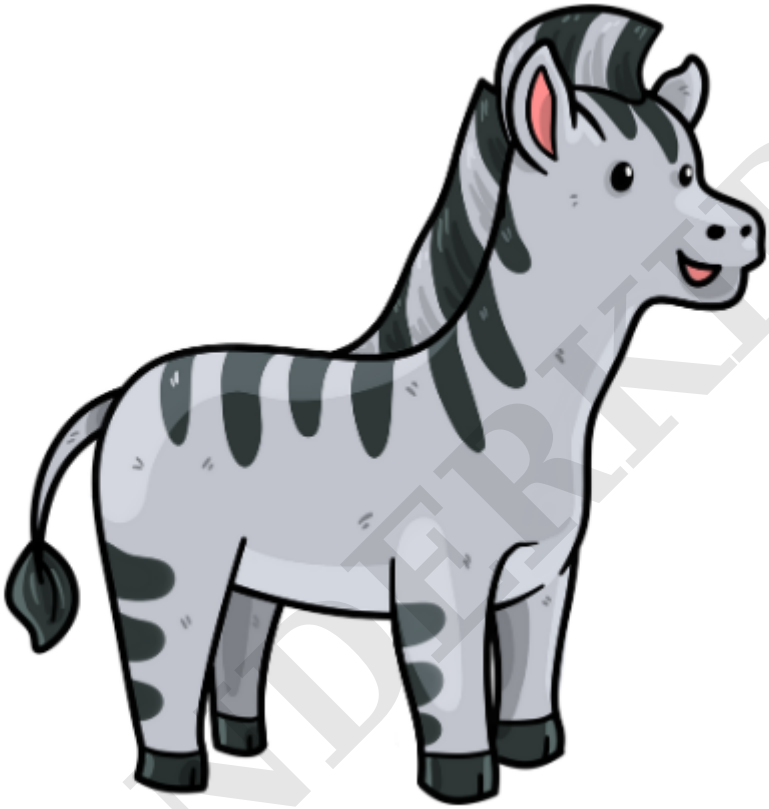

What would be the mirror image of the given figure?

A.

WONDERKIDS

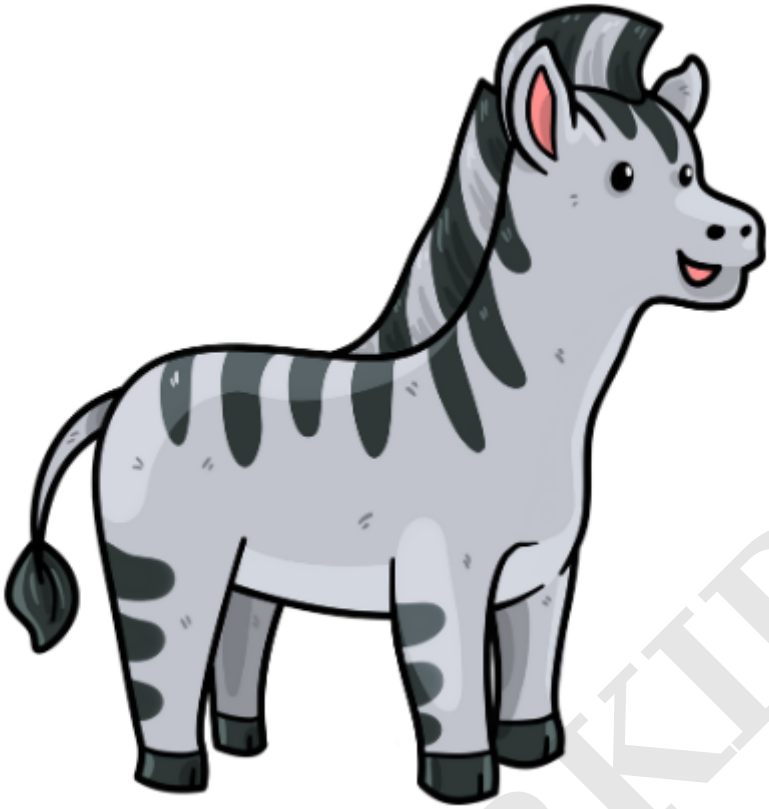

B.

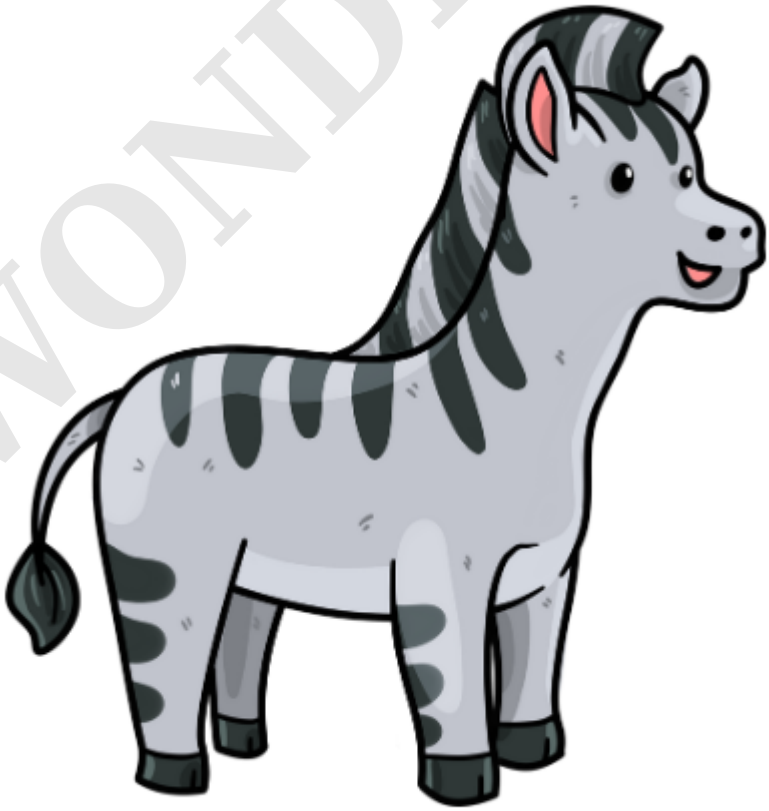

C.

WONDERKIDS

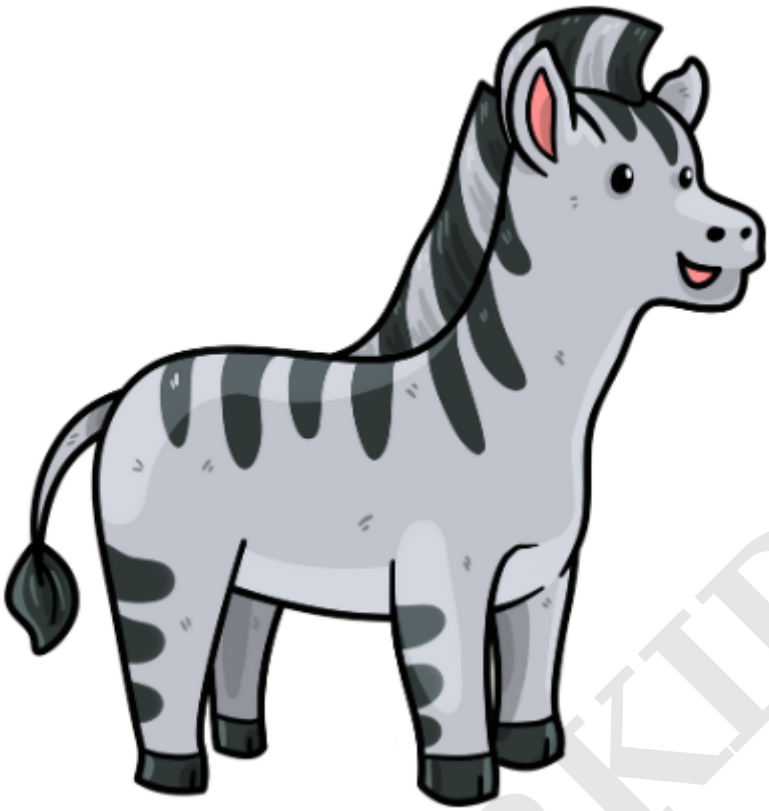

D.

Q10. What would be the mirror image of the given figure?

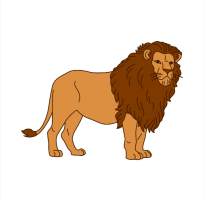

WONDERKIDS

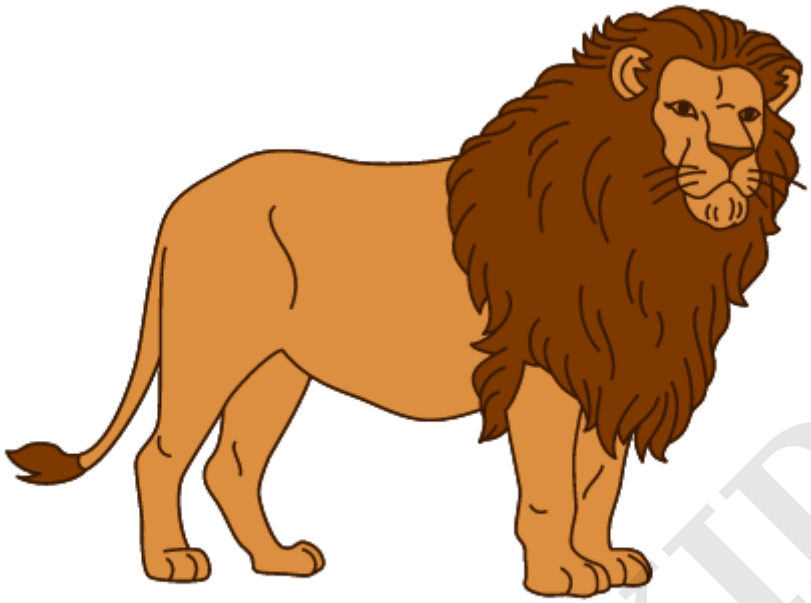

A.

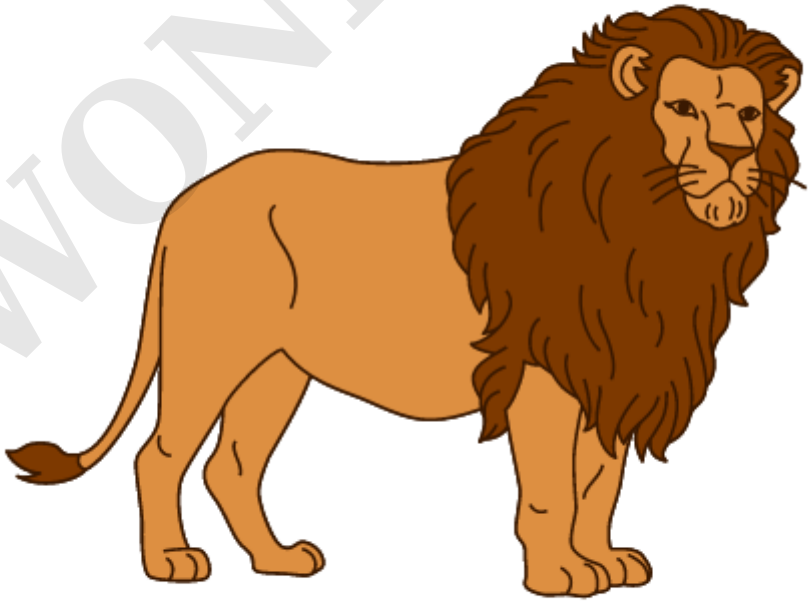

B.

WONDERKIDS

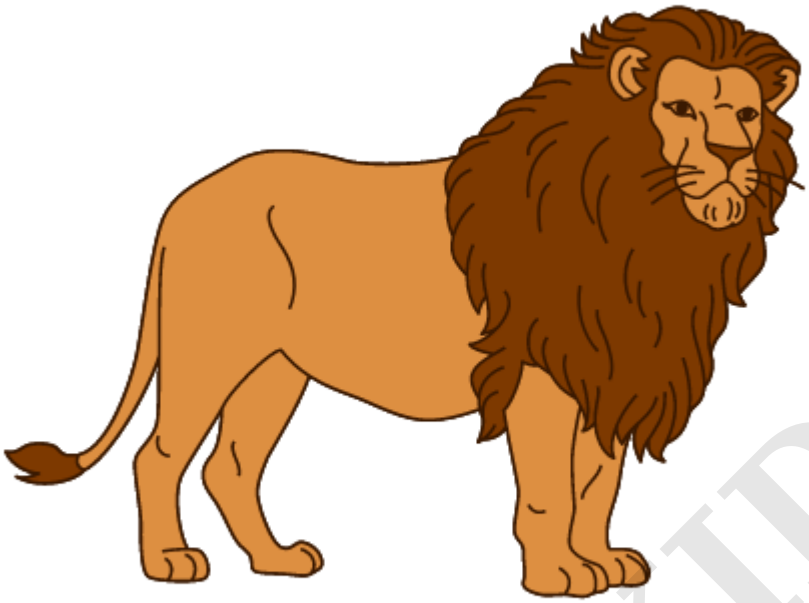

C.

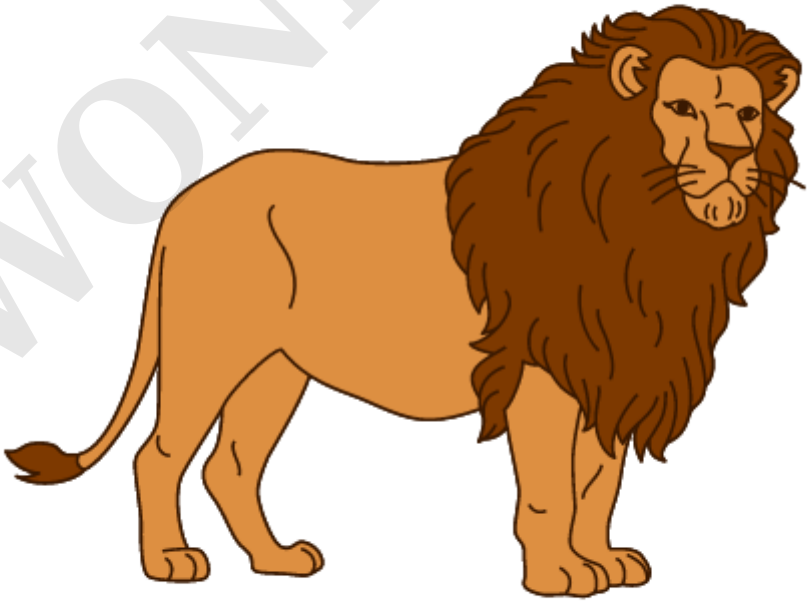

D.

WONDERKIDS

Answer Sheet

Q1. D	Q2. D	Q3. A
Q4. D	Q5. D	Q6. A
Q7. C	Q8. A	Q9. B
Q10. B		

WONDERKIDS